ASHOKA PUBLIC SCHOOL

JAMUI, BIHAR

Grade II

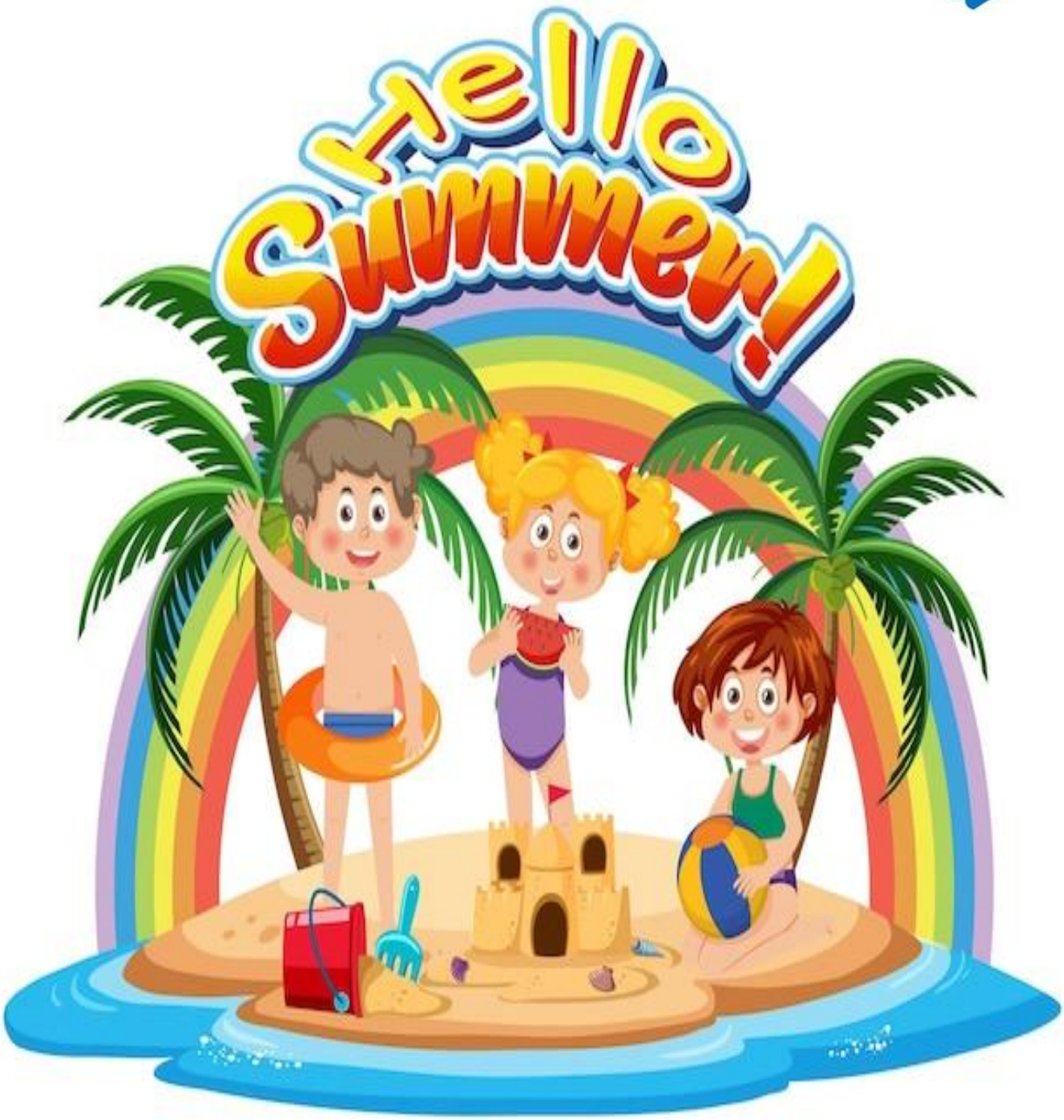

<u>Instructions</u>: Kindly take the printout of the worksheet of all the subjects and fill the answers in it.

<u>English</u>

1. **Fill in the blanks with 'a', 'an' or 'the':**
   - Polly is riding _____ bicycle.
   - I ate apple, _____banana and _____slice of bread.
   - _____Sun rises in _____east.
   - _____old man had_____ bag in his hand.
   - She is _____American.
   - This is _____untidy room.
   - _____Eskimo lives in _____igloo.
   - _____Moon shines at night.
   - _____Char Minar is in Hyderabad.
   - Aladdin had _____magic lamp.

2. **Complete the Masculine and Feminine genders of the following. Choose from the Help Box:**

a)	**Hen**	**c_ _k**
b)	**Horse**	**m_ _e**
c)	**Father**	**m_ _ _er**
d)	**Hero**	**he_ _ _ne**
e)	**Princess**	**pr_ _c e**
f)	**Lady**	**gen_ _ _m_ n**
g)	**Sister**	**b_ _ t h e r**

3. **Do practice of 1 page of cursive writing every day in four lines notebook.**

<u>MATHEMATICS</u>

FUN ACTIVITY-1

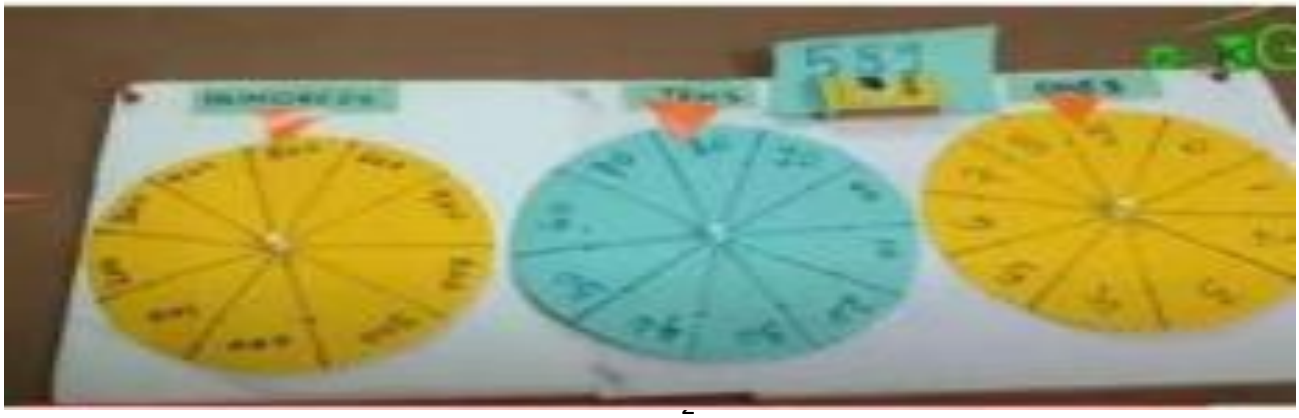

Do this activity using colored paper for better understanding the concept of place value and expanded form of numbers.

ACTIVITY-2 BRAINSTORMING

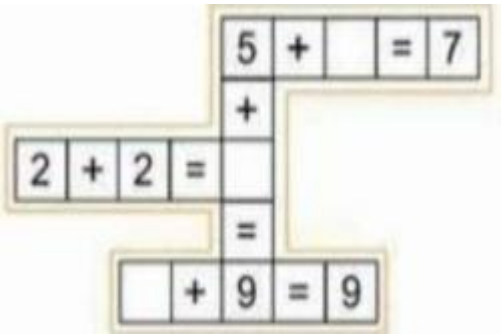

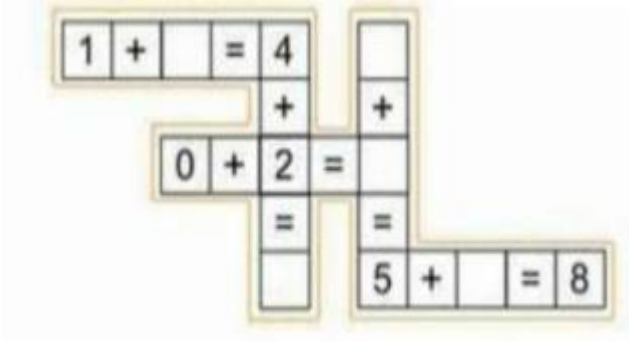

Solve the crossword puzzle based on multiplication and addition

ACTIVITY-3

Make a chart of tables 2 to 10 with a creative border using patterns.

Worksheet- 1

12	<	17	38		38
23		27	10		100
53		53	46		36
89		99	75		76
67		76	61		59
15		26	55		47
25		52	18		21

EVS

Q1. Introduce yourself and paste your photograph.

Let me introduce myself

My name is .....

My nickname is .....

I am ..... years old.

My birthday .....

I live in .....

The name of my school is ...

.....

My favorite subject is .....

My favorite sport is .....

My favorite food is .....

My favorite color is .....

my hobby is .....

I love .....

Q2.

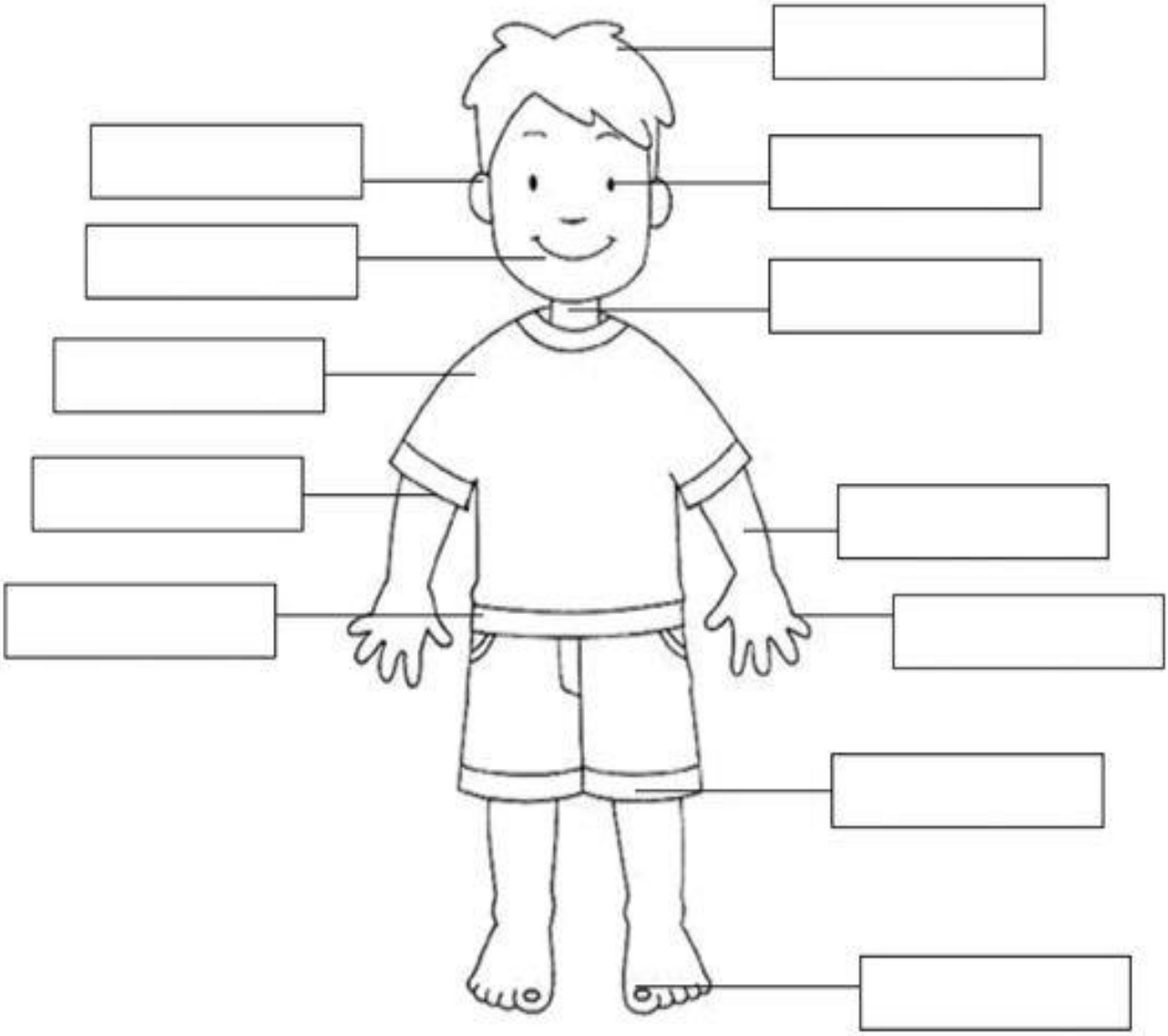

Identify the body parts.

Parts of body

hair	eye	waist	hand	knee	elbow
shoulder	foot	lip	neck	fingers	ear

Q3. Read the sentences below. Fill in the blanks with name of body parts.

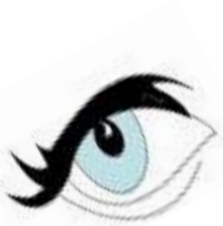

I smelled the sweet scent with my _____.

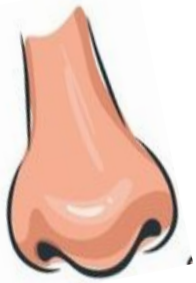

He put the berry in his _____ to taste it.

My _____ were tired after running all day.

Mom dipped her _____ into the cool water.

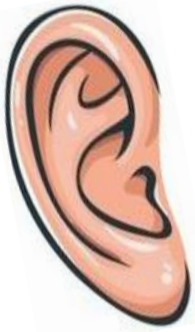

The class clapped their _____ at the end.

Bob had cake frosting on his _____.

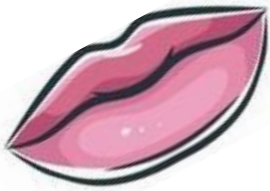

I opened my _____ to see the movie.

Q4. Draw a ☺ for healthy eating habits:

1. Brush your teeth twice a day.
2. Skip your breakfast.
3. Avoid Junk food.
4. Wash your hands before and after meals.
5. Drink clean water.

Computer

a) Write any five places where you have seen computer.

1. ……

2. ……

3. ……

4. ……

5. ……

b) Write any five uses of the computer.

1. ……

2. ……

3. ……

4. ……

5. ……

c)

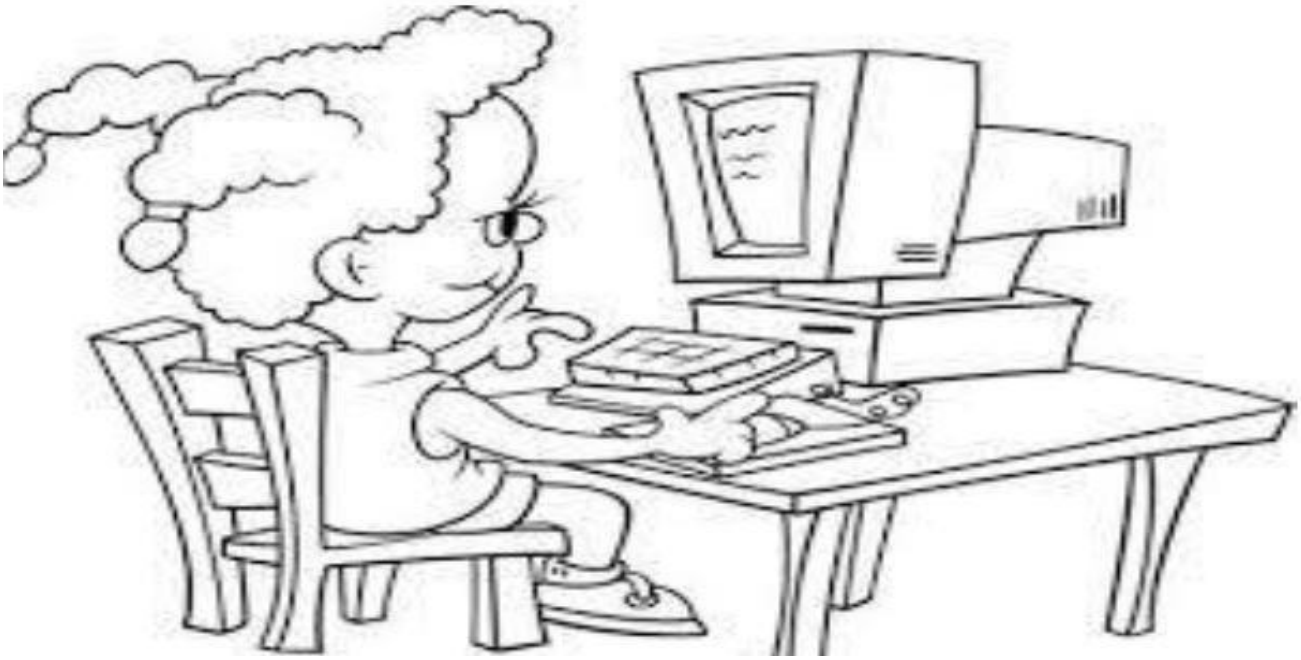

Colour it.

d) Write the name of different types of the computer.

1. ……

2. ……

3. ……

4. ……

e) In a colourful A4 size sheet, draw the the figure Computer.

<u>Hindi</u>

लिंग

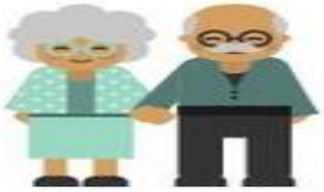

लिंग बदलो - (जैसे : दादा-दादी।)

लड़का - _____

नाना - _____

चाचा - _____

मामा - _____

आदमी - _____

मुर्गा - _____

घोड़ा - _____

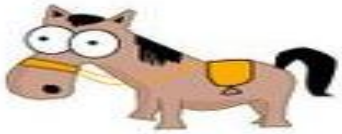

सही जोड़ी मिलाइए।

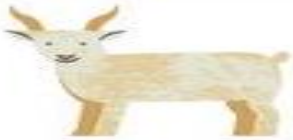

राजा	मोरनी
देव	बकरी
भाई	शेरनी
काका	देवी
शेर	काकी
मोर	रानी
बकरा	बहन

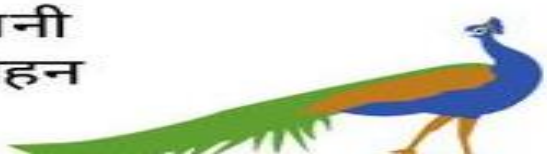

प्रश्न1) दिये गए अपठित गद्यांश को पढ़कर प्रश्नों के उत्तर लिखिए –

गाय और शेर

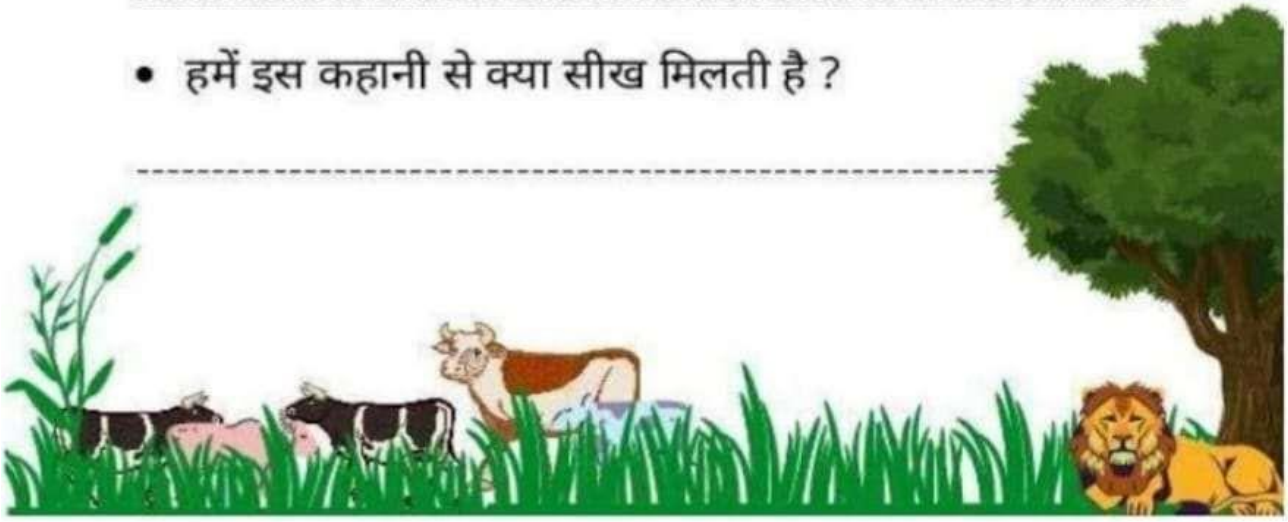

अपठित गद्यांश पढ़कर नीचे लिखे प्रश्नों को हल करें।

पांच गायें एक जंगल में रहती थी।वे एक बड़े से हरे घास के मैदान से ताजी- ताजी घास खाती थी। वे बहुत अच्छी दोस्त थी। वे एक साथ मिल-जुल रहती थीं।ताकि शेर उन पर हमला न कर पाए।

एक दिन ,उन पाँचो गायों के बीच लड़ाई हो गई और सभी अलग-अलग जगहों से घास खाने लगीं। शेर ने सोचा इस मौके का फायदा उठाया जाये ,और शेर ने एक- एक करके सारी गायों को मार डाला।

सीख - एकता में ही ताकत होती है।

- इस कहानी में कितनी गायें हैं ?

- गायें आपस में मिलजुल कर क्यों रहती थी?

- हमें इस कहानी से क्या सीख मिलती है ?

Project Work

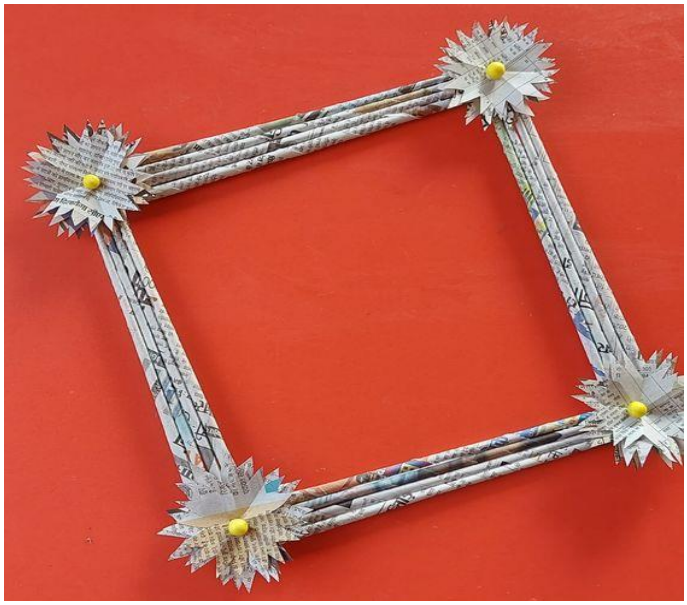

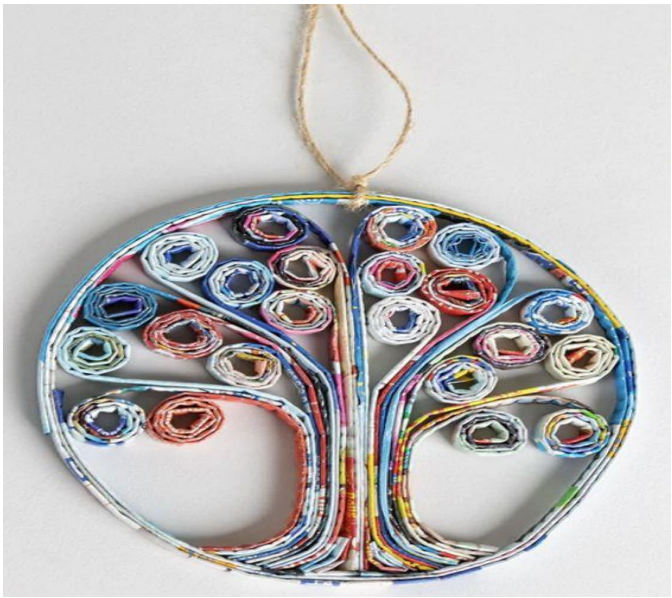

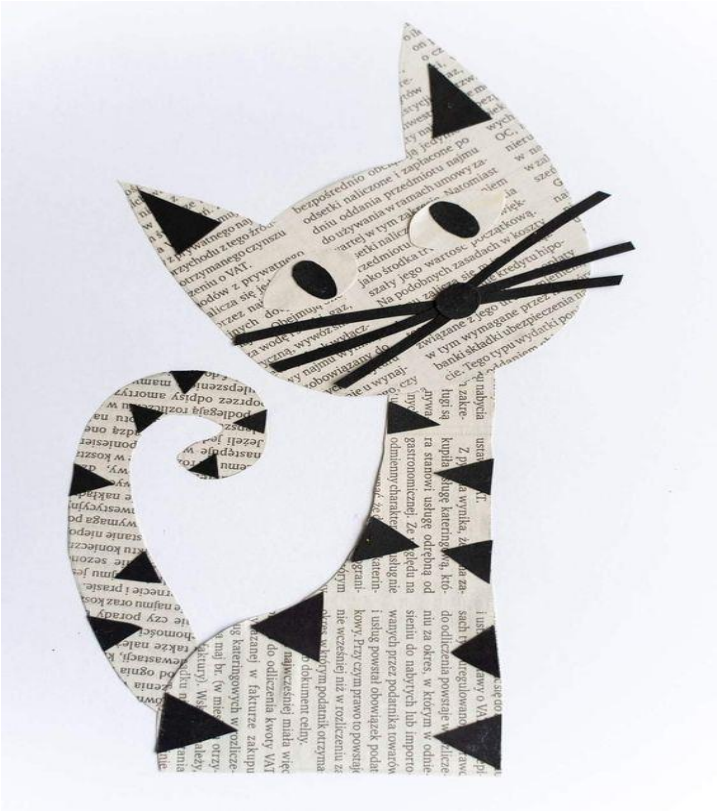

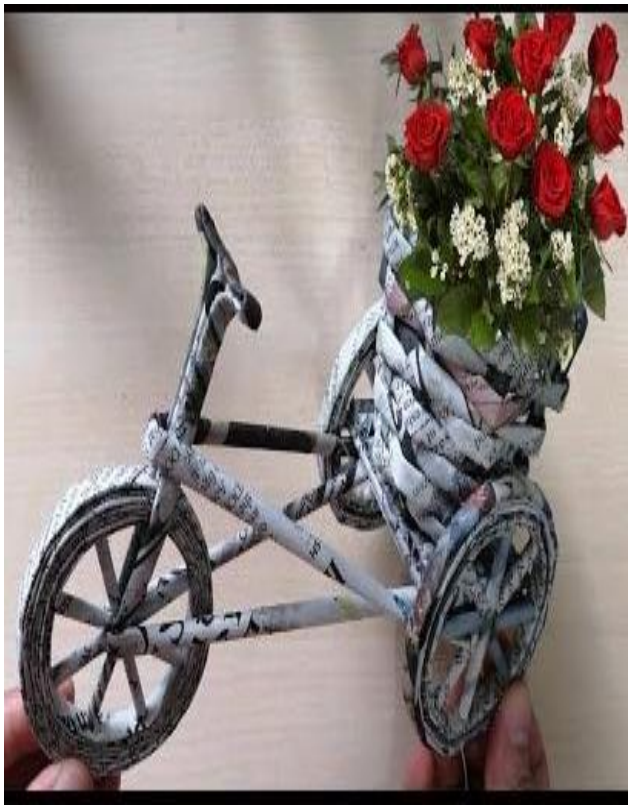

Prepare a model by using newspaper. Some examples are given below.

Father's Day Project

Objective: Complete the provided craft design to create a thoughtful and personalized gift for your father or a father figure in your life.

Instructions:

1. **Design Template:** Enclosed with this message is a craft design template. This will be your guide for creating the Father's Day craft. Make sure to follow the instructions carefully.

2. **Materials:** Use the materials specified in the template. If any additional materials are needed, they should be easily available at home. Feel free to add your own creative touches!

3. **Personal Touch:** Even though you are following a template, try to include a personal element. You can add a heartfelt message, decorate it with colours or patterns your father likes, or incorporate something that represents a shared memory.

4. **Neatness and Presentation:** Pay attention to the neatness and overall presentation of your craft. Take your time to ensure it looks special and well-made.

Submission:

Deadline: Your completed craft should be submitted on the first day of school after the holidays.

Presentation: Be prepared to share your craft with the class and talk about why you think it will be meaningful for your father.

We hope this project will be a fun and meaningful activity for you during the holidays. Take this opportunity to show your appreciation and love for your father in a creative way. We look forward to seeing your wonderful creations!

Have a great holiday and happy crafting!

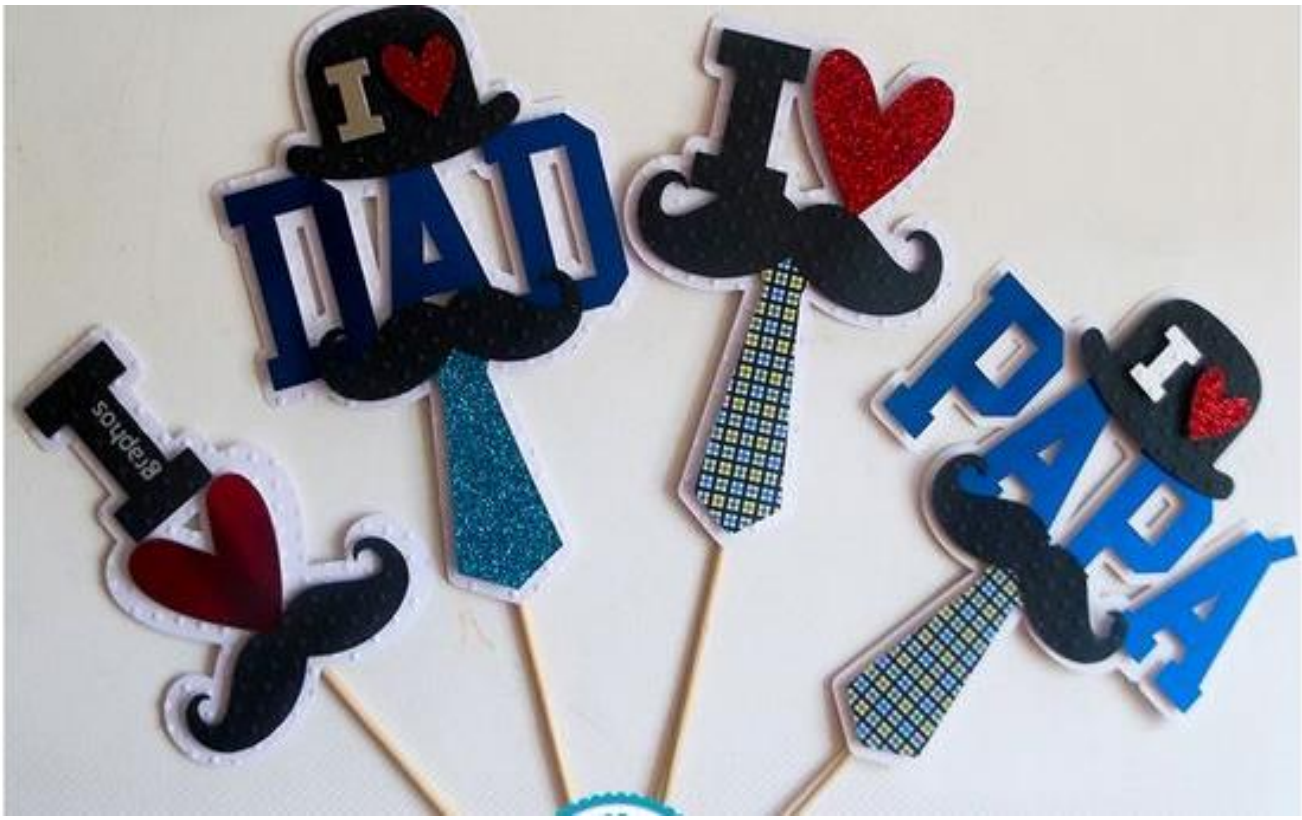

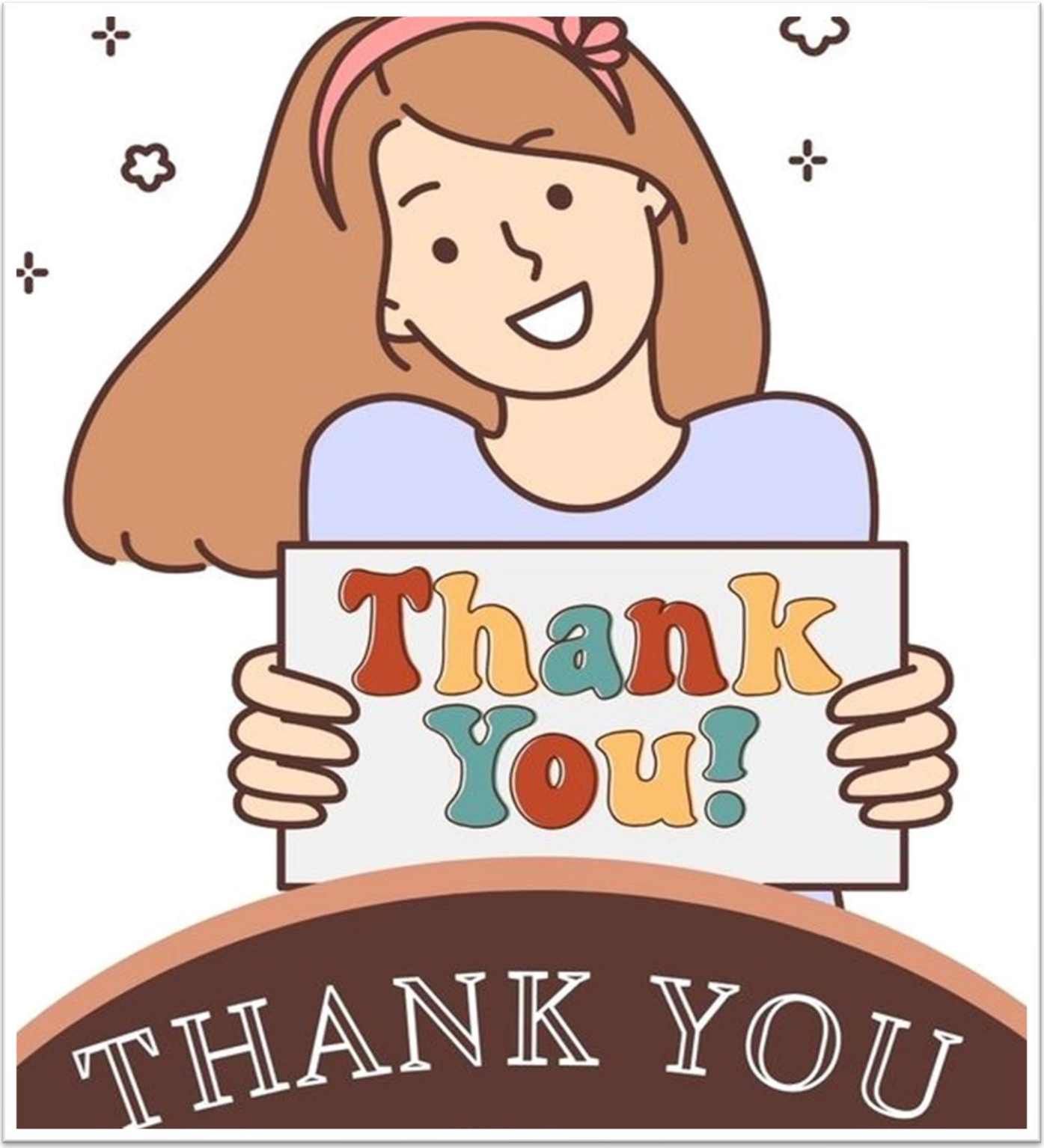

for

your hard work.

Enjoy your summer break and don't forget your homework.